Finding Angles With the Calculator Part II (Std A4c) **Name_____**

Find all possible solutions to the given trig expression and sketch the two terminal sides on the axes below. Start with angles between 0° and 360°

1)

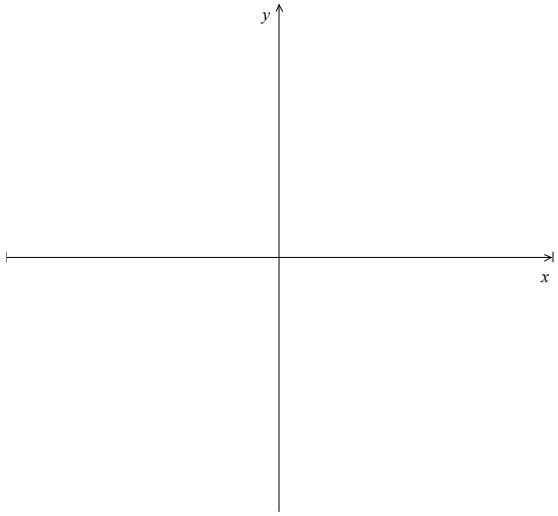

$\sin\theta = 0.9781476007$

2)

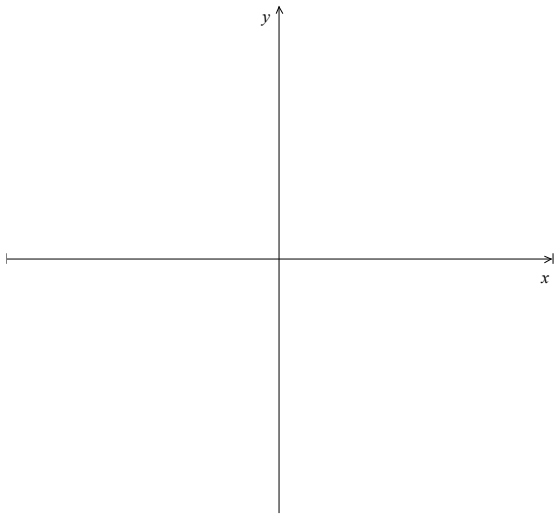

$\cos\theta = -0.999390827$

3)

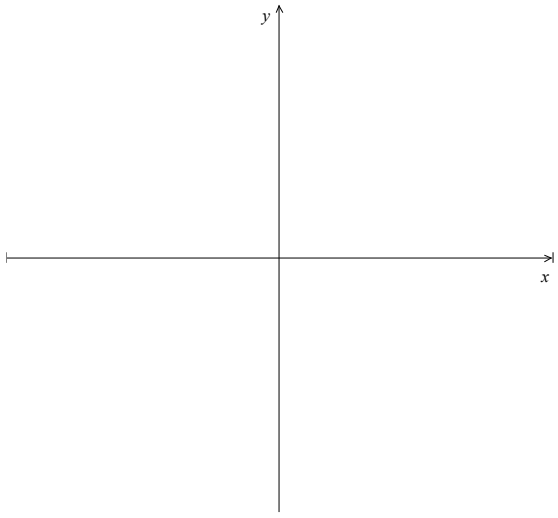

$\tan\theta = -1.732050808$

4)

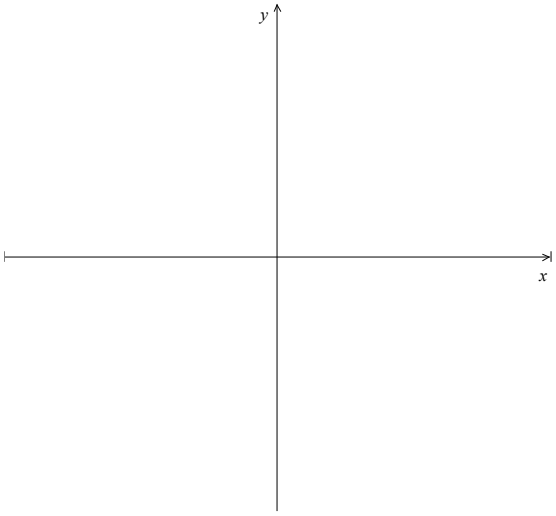

$\csc\theta = -2.9238044$

5)

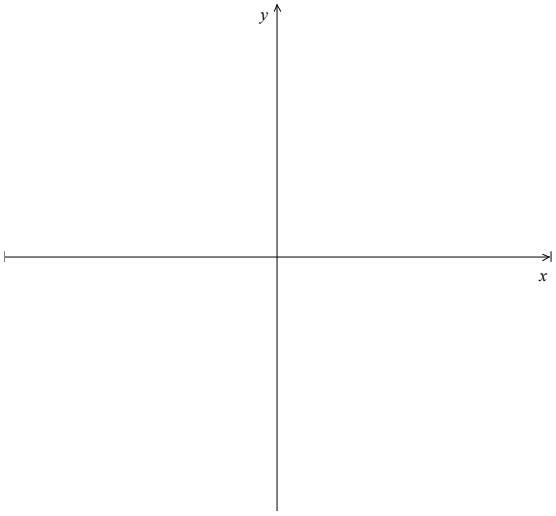

$\sec\theta = 1.305407289$

6)

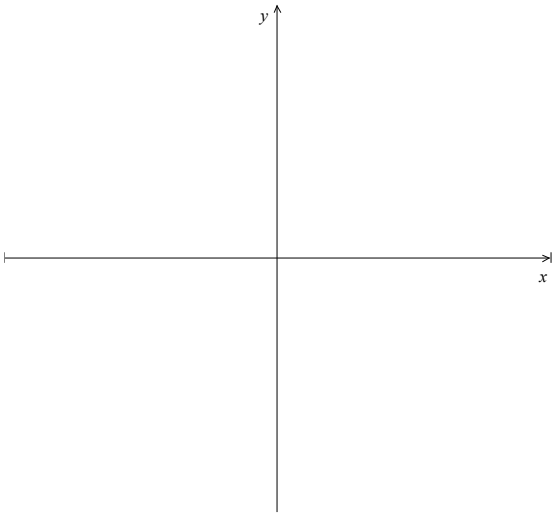

$\cot\theta = 0.1583844403$